MISSION SSC 2023

REASONING

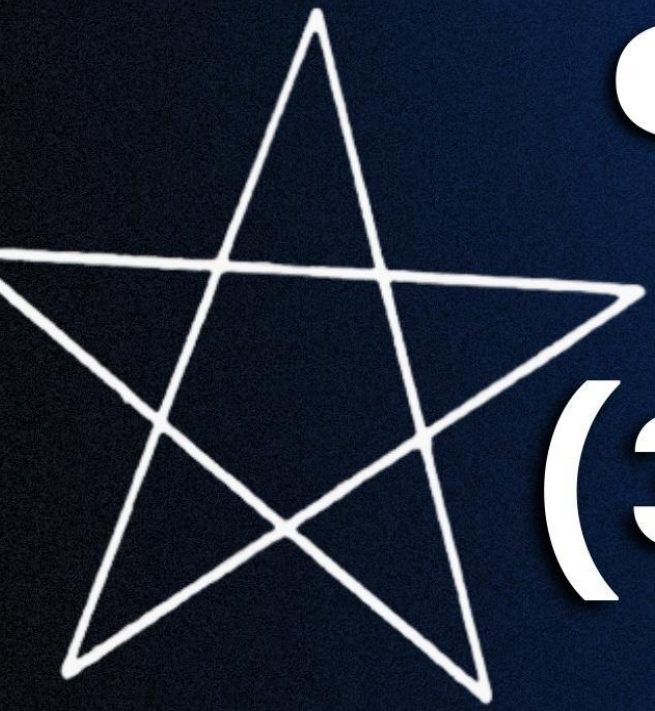

COUNTING FIGURES
(आकृति गिनना)

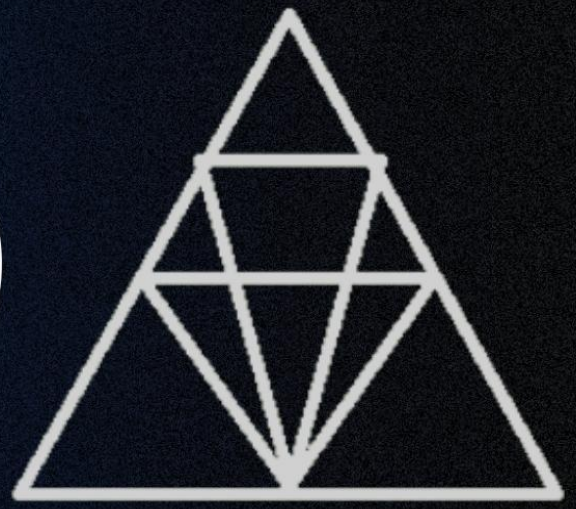

SSC STENO/CHSL/CGL/MTS

BY REASONING GURU

LIVE 04:00 PM

Q.1

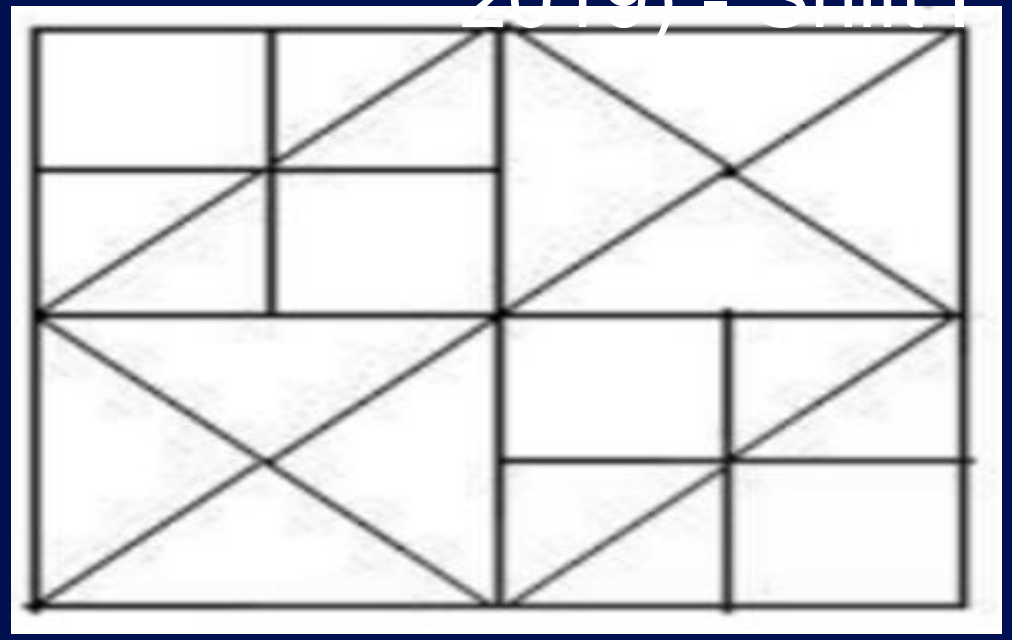

How many squares are there in the following figure?

निम्नलिखित आकृति में कितने वर्ग हैं?

SSC CGL - Pre (04 June 2019) - Shift I

(A)12
(B) 16
(C) 13
(D) 14

https://t.me/mahendras

Q.2

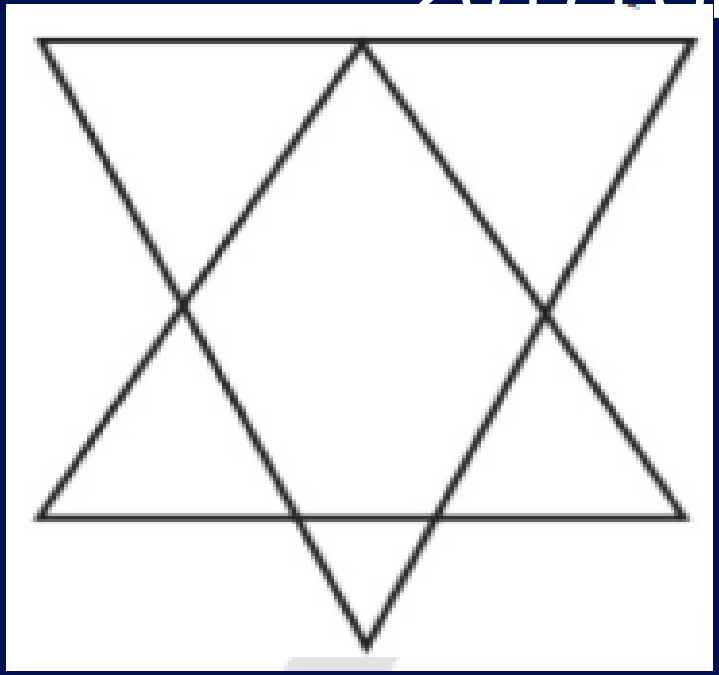

How many triangles are there in the given figure ?

दी गई आकृति में कितने त्रिभुज हैं?

SSC CPO - (03 July 2017) Shift-I

(A)6
(B)7
(C)8
(D)10

https://t.me/mahendras

Q.3.

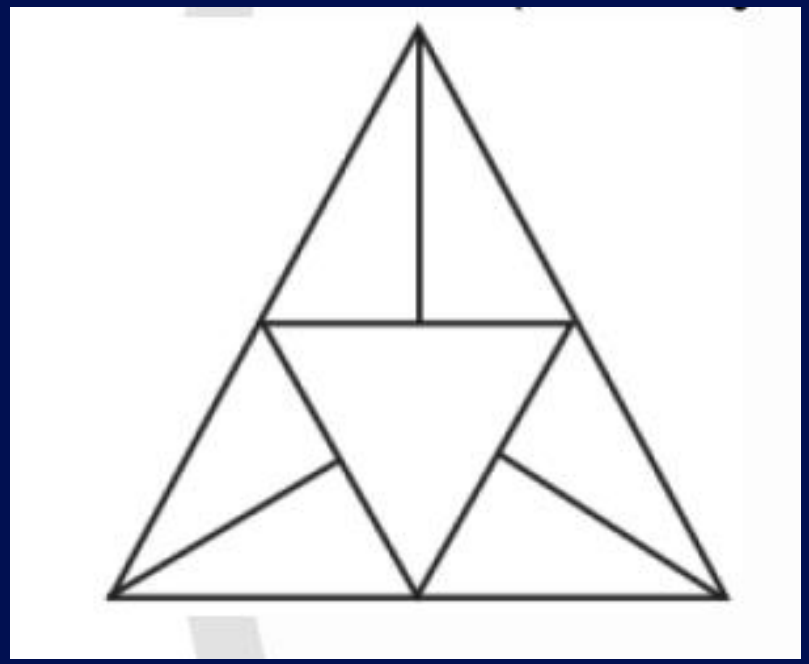

How many triangles are there in the given figure ?

दी गई आकृति में कितने त्रिभुज हैं?

SSC CPO - (03

Ju

(A)10
(B)11
(C)12
(D)14

https://t.me/mahendras

Q.4.

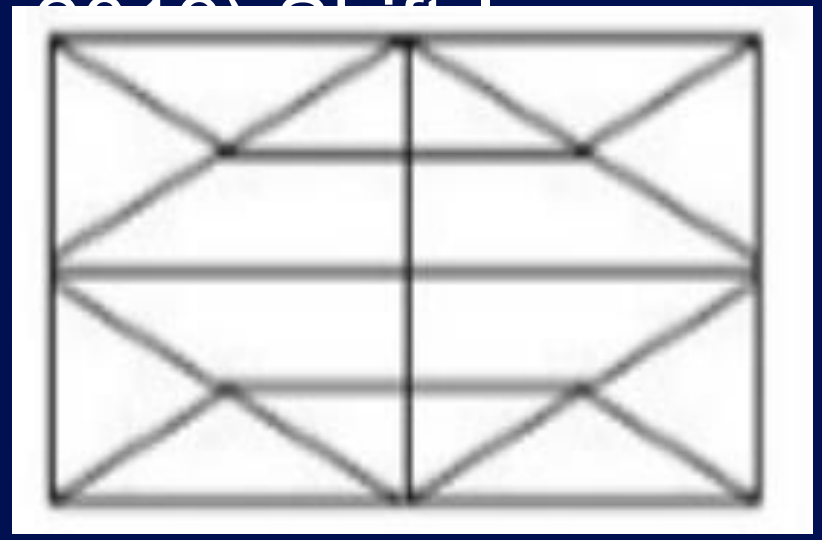

How many triangles are there in the given figure ?

दी गई आकृति में कितने त्रिभुज हैं?

SSC CPO (SI) - (11 December 2019) Shift-I

(A)27
(B)26
(C)20
(D)24

https://t.me/mahendras

Q.5.

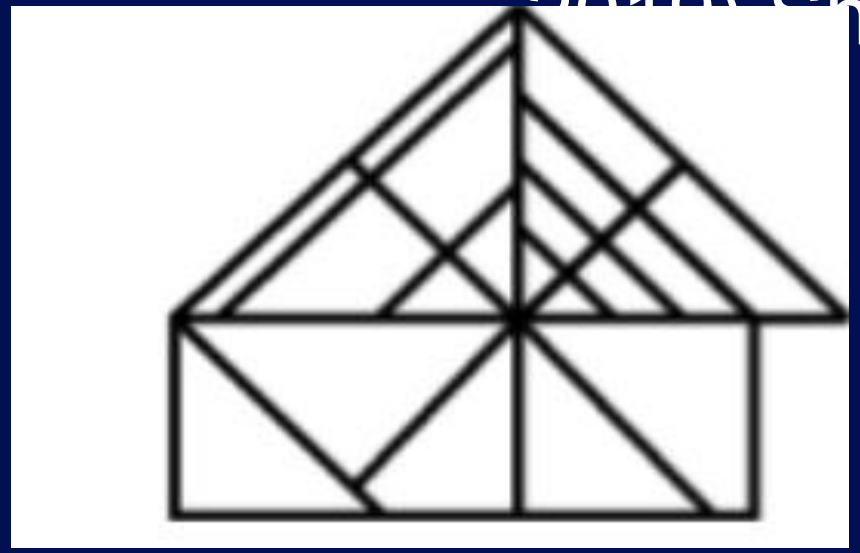

How many triangles are there in the given figure ?

दी गई आकृति में कितने त्रिभुज हैं?

SSC CHSL -Pre- (08 July 2019) Shift-2

(A)27
(B)26
(C)24
(D)25

https://t.me/mahendras

Q.6.

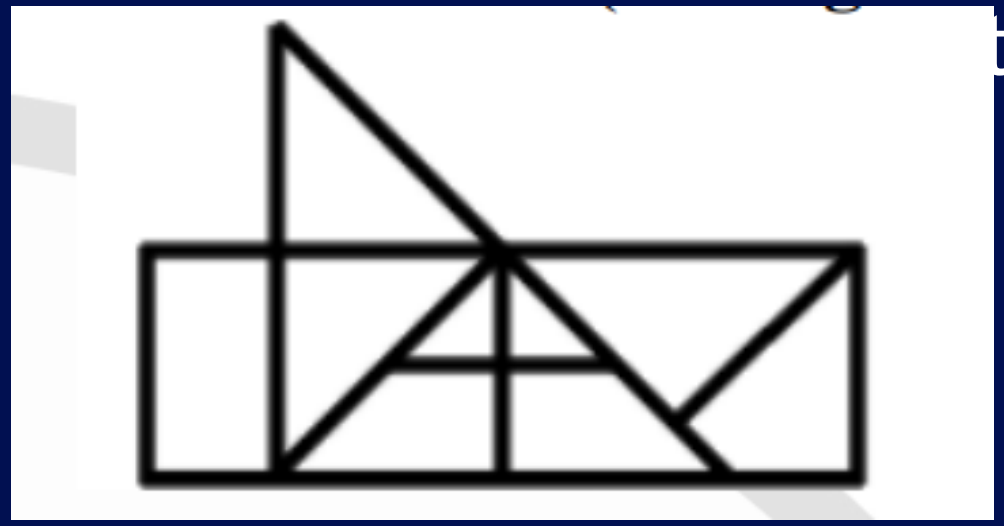

How many triangles are there in the given figure ?

दी गई आकृति में कितने त्रिभुज हैं?

SSC CGL Pre (13 August

(A)10
(B)12
(C)11
(D)13

https://t.me/mahendras

Q.7.

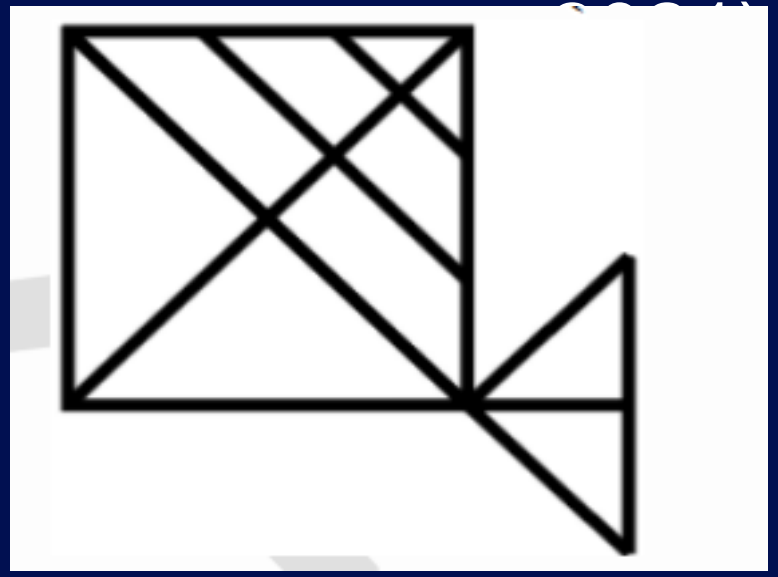

How many triangles are there in the given figure ?

दी गई आकृति में कितने त्रिभुज हैं?

SSC CGL Pre (16 August 2024) Shift-I

(A)17

(B)18

(C)1

https://t.me/mahendras

Q.8.

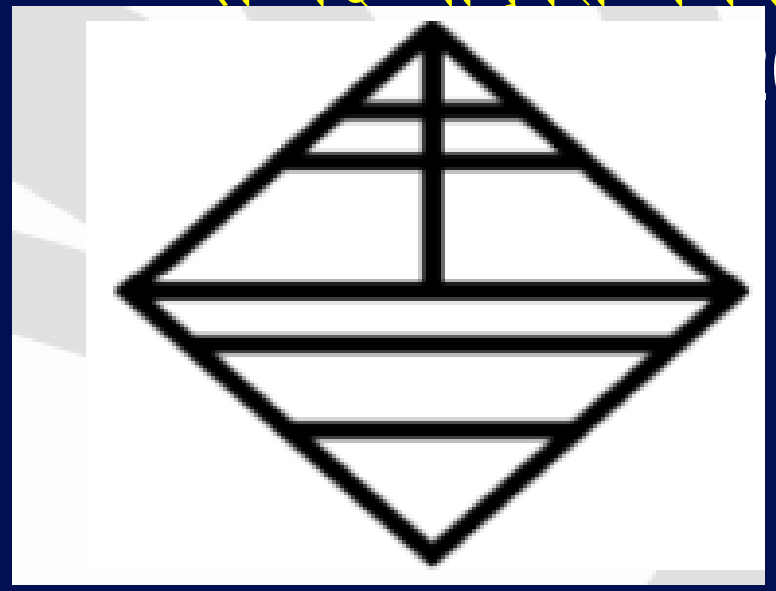

How many triangles are there in the given figure ?

दी गई आकृति में कितने त्रिभुज हैं?

SSC CHSL Pre (12 April 2021) Shift-I

(A)11
(B)14
(C)12
(D)13

https://t.me/mahendras

Q.9.

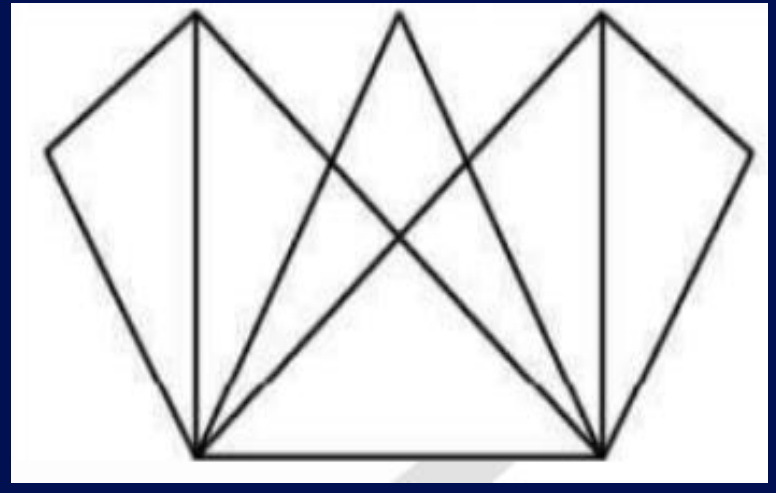

How many triangles are there in the given figure ?

दी गई आकृति में कितने त्रिभुज हैं ?

SSC CGHL Pre (13 April Shift-I

(A)12
(B)18
(C)16
(D)14

https://t.me/mahendras

Q.10

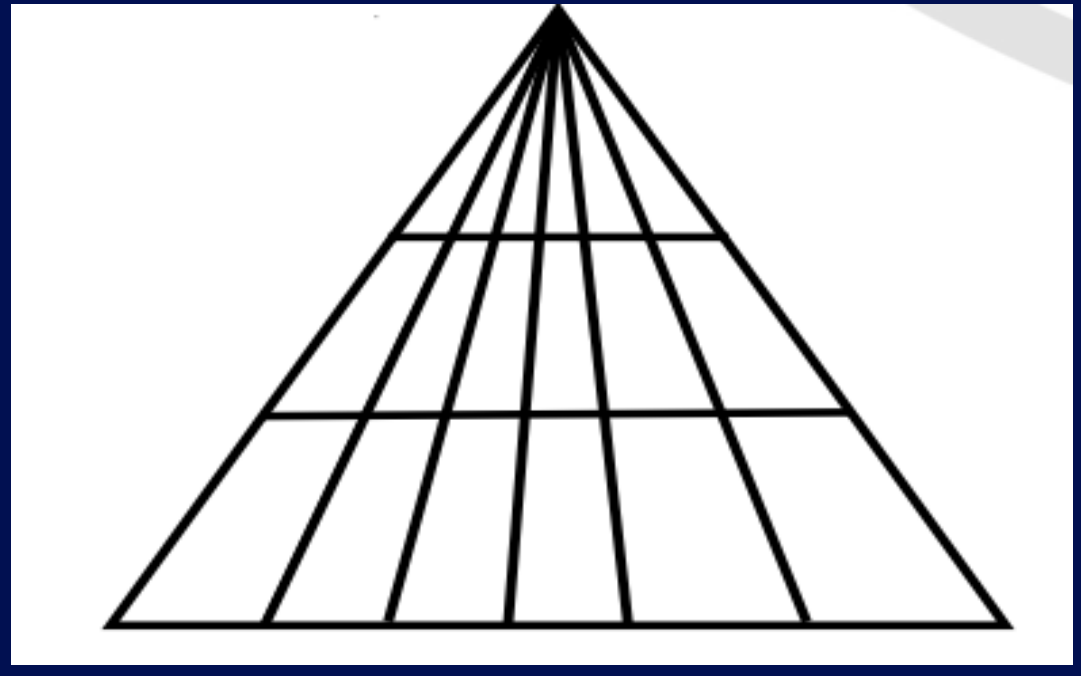

. How many triangles are there in the given figure ?

दी गई आकृति में कितने त्रिभुज हैं?

(A) 60

(B) 64

(C)

https://t.me/mahendras

Q.11

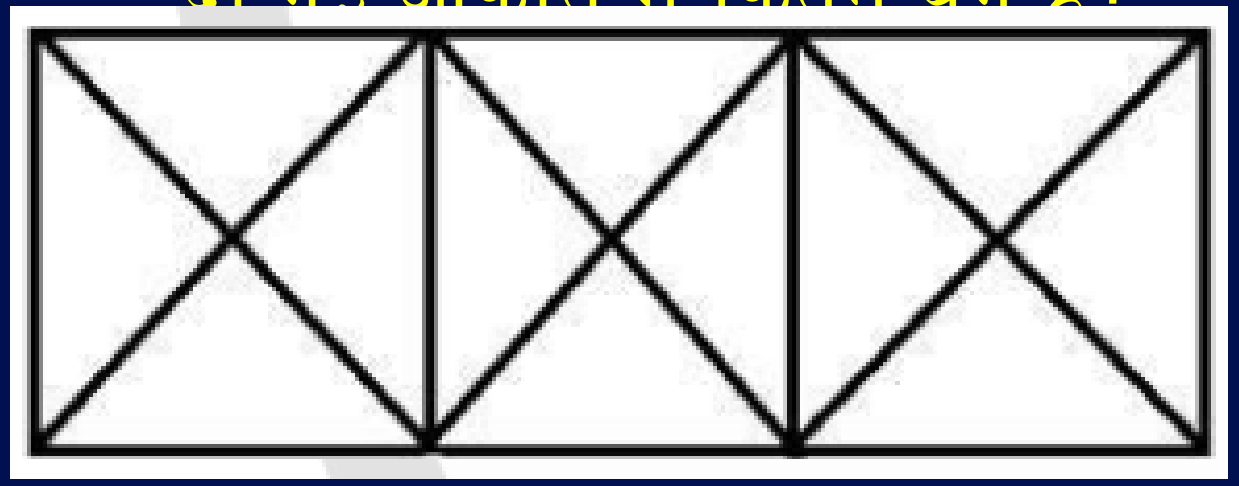

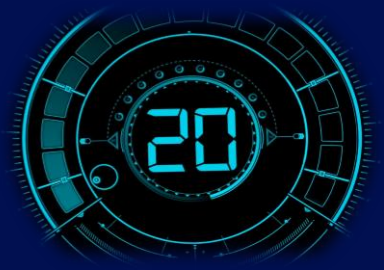

How many squares are there in the given figure?

दी गई आकृति में कितने वर्ग हैं?

(A)6
(B) 4
(C) 3
(D) 5

https://t.me/mahendras

Q.12

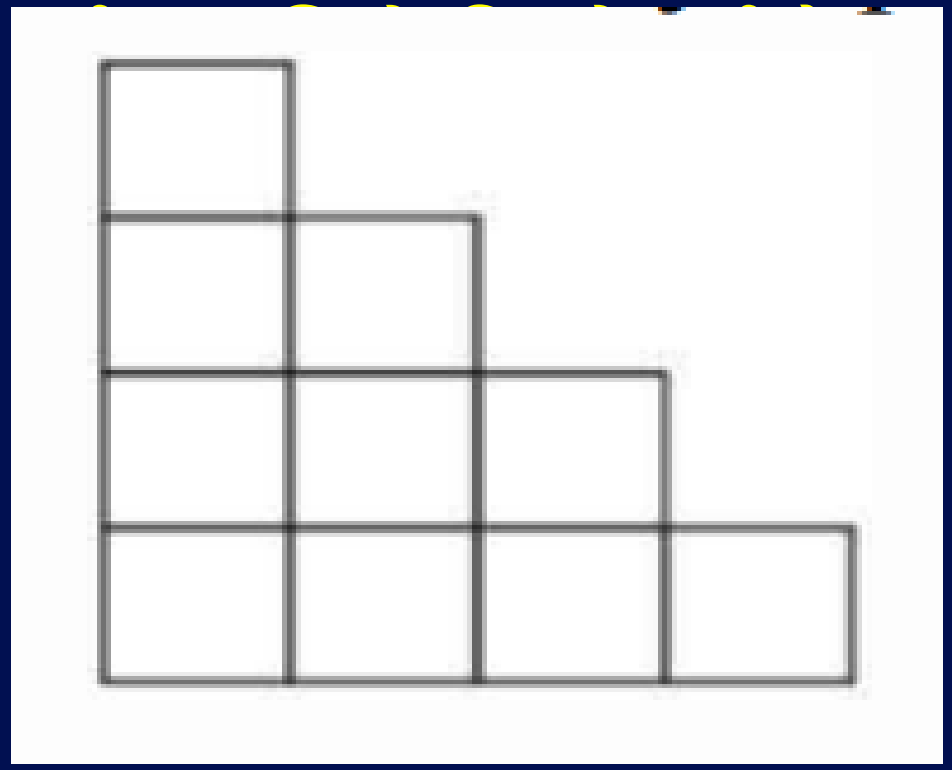

How many squares are there in the given figure?

दी

(A)15
(B) 13
(C) 11
(D) 18

https://t.me/mahendras

Q.13

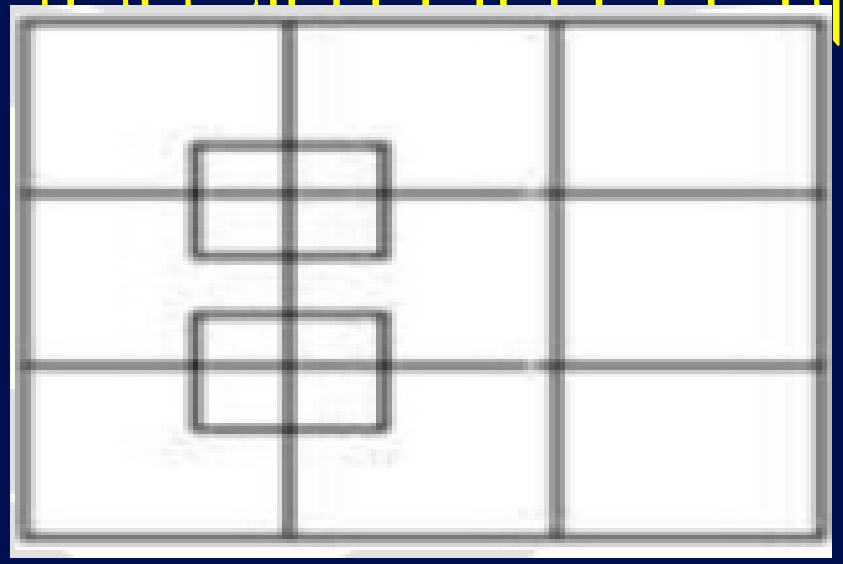

How many squares are there in the given figure?

दी गई आकृति में कितने वर्ग हैं?

(A)27
(B) 25
(C) 24
(D) 26

https://t.me/mahendras

Q.14

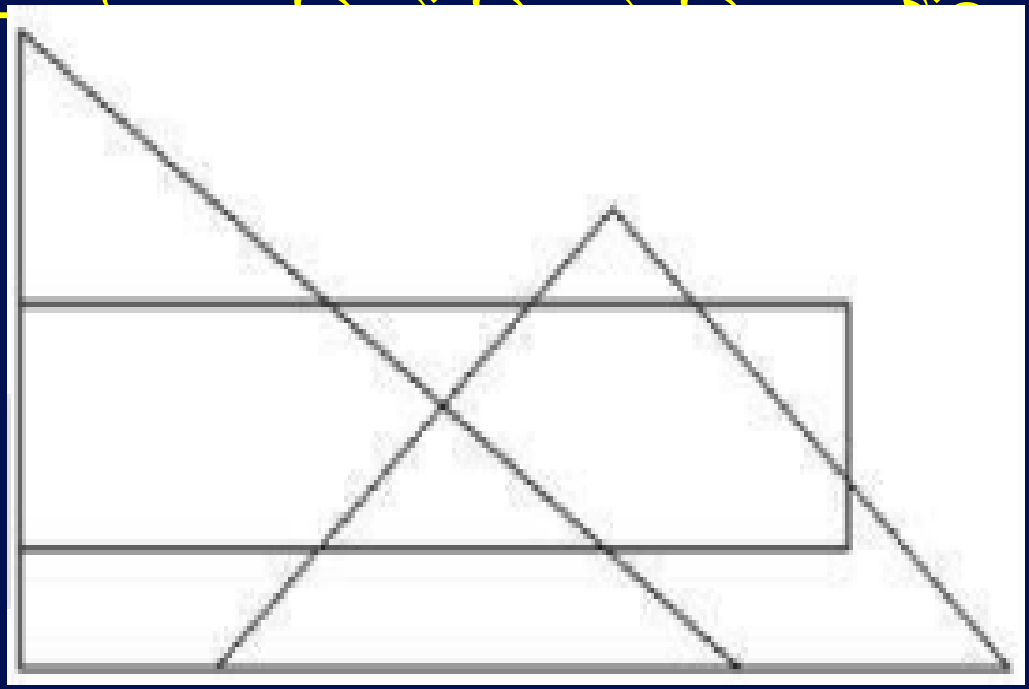

How many triangles are there in the given figure?

दी

(A)5
(B) 7
(C) 8
(D) 9

https://t.me/mahendras

Q.15

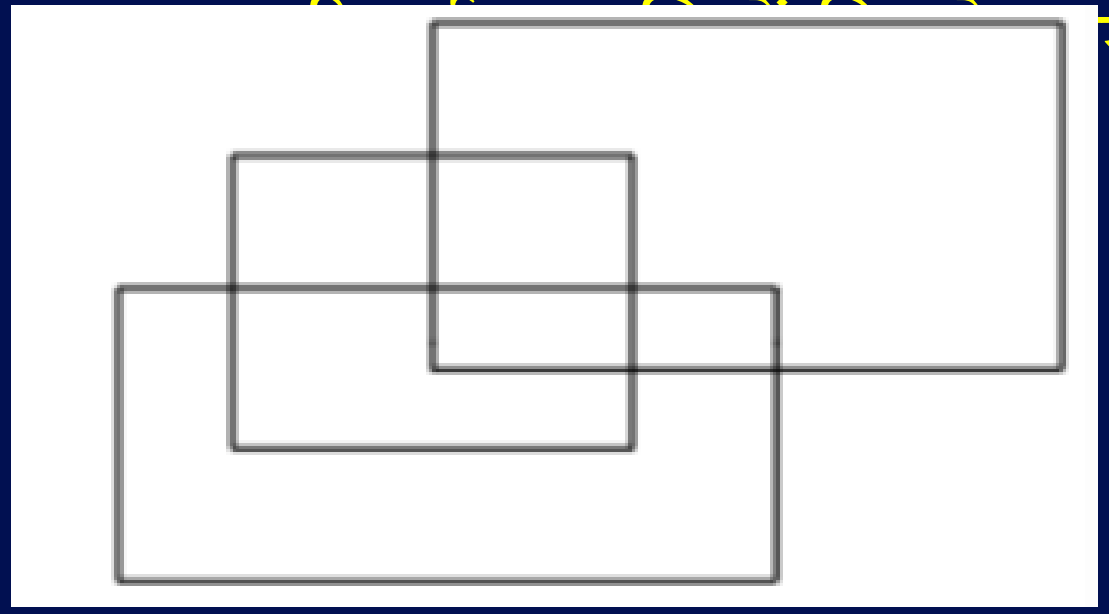

How many rectangles are there in the given figure?

यत हैं?

(A)12
(B) 9
(C) 10
(D) 11

https://t.me/mahendras

THANK YOU